Fruit Seller

Name _____ Date _____
Class _____
School Name _____

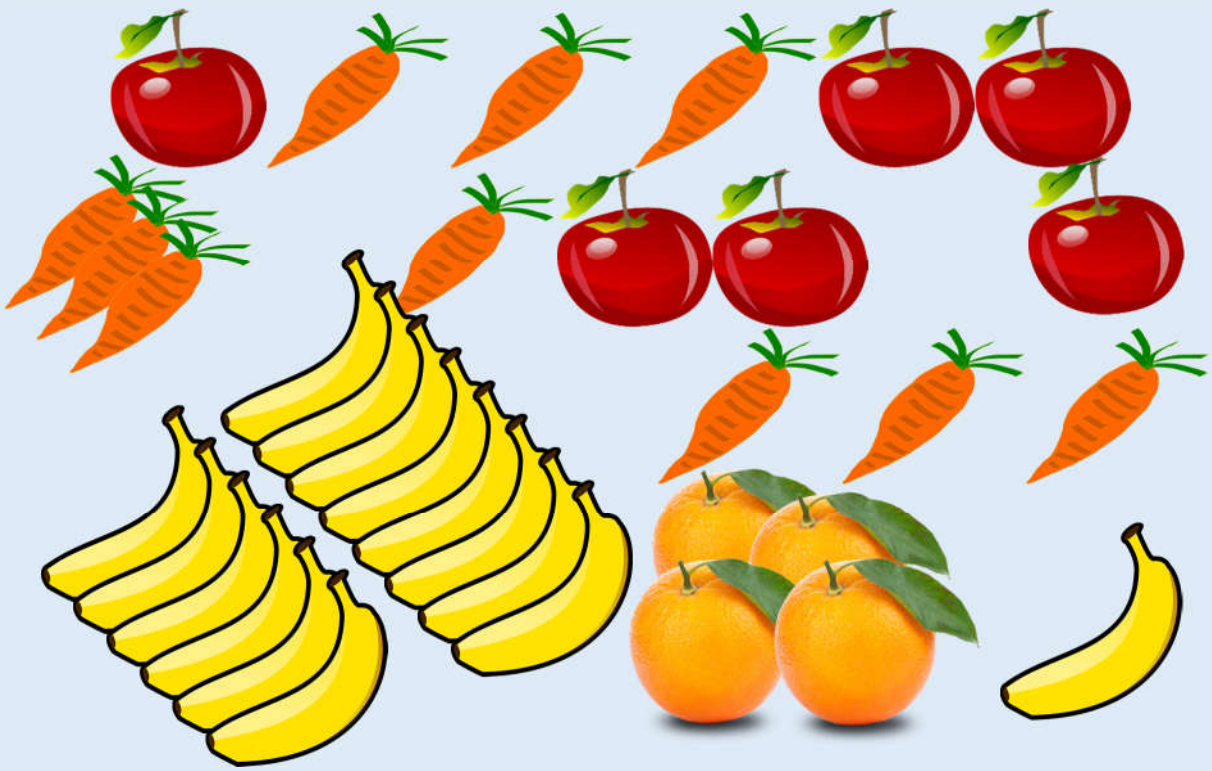

The fruits in the basket of fruit sellers are shown below,

Find out:-

1. Total number of fruits are _____
2. Count the number of 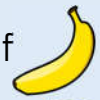 _____
3. Count the number of 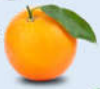 _____
4. Count the number of 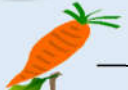 _____
5. Count the number of 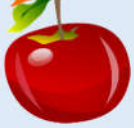 _____

© 2020 by www.gowithquiz.com All right reserved.